SPECIAL SUPPLE B.TECH/AEIE/BT/CE/CHE/CSE/ECE/EE/IT/ME/1ST SEM/MECH 1101/2018

ENGINEERING MECHANICS
(MECH 1101)

Time Allotted : 3 hrs **Full Marks : 70**

Figures out of the right margin indicate full marks.

Candidates are required to answer Group A and any 5 (five) from Group B to E, taking at least one from each group.

Candidates are required to give answer in their own words as far as practicable.

Group – A
(Multiple Choice Type Questions)

1. Choose the correct alternative for the following: **10 × 1 = 10**

(i) The angle between $\hat{i}+\hat{j}$ *and* $\hat{j}-\hat{i}$ is
(a) 180° (b) 0° (c) 270° (d) 90°.

(ii) Given $\vec{F}_1 = -5\hat{j}-4\hat{k}$ and $\vec{F}_2 = 3\hat{i}-5\hat{k}$. The magnitude of the scalar product of these vectors is
(a) -28 (b) 20 (c) 13 (d) 5.

(iii) A body of mass 100 grams is at rest on a horizontal table. The reactive force of the body is
(a) 100 dyne (b) 981dyne (c) 98.1 k dyne (d) 981 N.

(iv) A force 1000 N is acting along a direction 30° inclined with positive x axis. The magnitude of y component of the force is
(a) 500 (b) 1000 (c) 500 N (d) 1000√3 N.

(v) The distance $\bar{Y}$ from the base 'b' of a triangle of height 'h' to the centroid of its area is
(a) $h/3$ (b) $2h/3$ (c) $b/3$ (d) $2b/3$.

(vi) The centroidal distance of a circular area of radius r from the diameter is
(a) $\frac{4r}{3\pi}$ (b) $\frac{2r}{3\pi}$ (c) zero (d) r.

(vii) Moment of inertia of a rectangle of base b and height h about the centroidal axis parallel to base is
(a) $\frac{bh^3}{36}$ (b) $\frac{bh^3}{12}$ (c) $\frac{bh^3}{3}$ (d) $\frac{bh^3}{4}$

(viii) Which law for ductile materials is valid within proportional limit?
(a) Hook's Law (b) D'Alemberts Law
(c) Newton's Law (d) Bernoulli's Law.

(ix) Equation of motion of a particle is $s = 2t^3 - 5t^2 - 10$, where s is displacement in meters and t is time in seconds. Acceleration of the particle after 1 second will be
(a) 4 m/s^2 (b) 8 m/s^2
(c) 16 m/s^2 (d) 2 m/s^2

(x) The ratio of limiting friction 'F' and normal reaction 'N' is known as
(a) coefficient of friction (b) angle of friction
(c) angle of repose (d) sliding friction.

Group – B

2. (a) Explain the principle of Transmissibility of forces and displacement vector.

(b) Find the perpendicular distance from the point A(1, 2, 3) to the line joining the origin O and the point B (2, 10, 5).

(4 + 2) + 6 = 12

3. (a) Explain following vectors:
(i) Free vector (ii) Unit vector.

(b) A force of 200 N is directed along the line drawn from the point $P(5,2,4)$ to the point $Q(3,-5,6)$. Determine the moment of this force about a point $A(4,3,2)$. The distances are in meters.

(2 + 2) + 8 = 12

Group – C

4. (a) What is free body diagram? Explain distributed load.

(b)

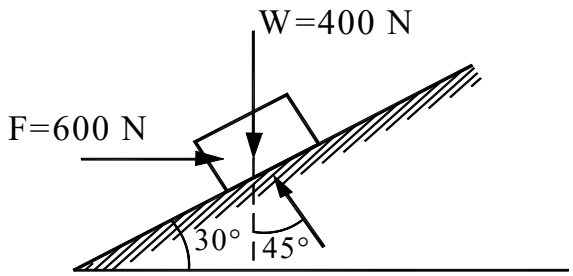

Fig.1

(2 + 2) + 8 = 12

The block shown is acted on by its weight W = 400 N, a horizontal force F = 600 N and the pressure P exerted by the inclined plane. The resultant R of these forces is parallel to the incline. Determine P and R. Does the block move up or down the incline?

5.

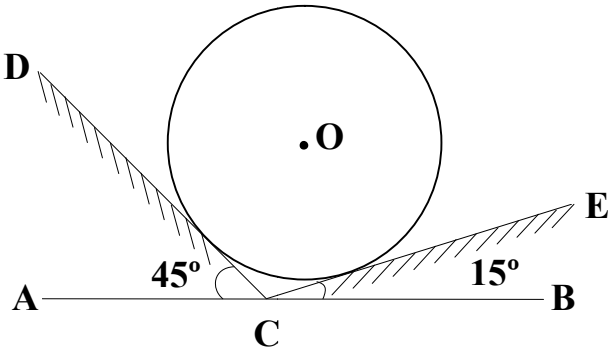

(a) A smooth circular cylinder of radius 1.5 cm is lying in a rectangular groove as shown in Fig.2. Find the reactions at the surfaces of contact, if there is no friction and the cylinder weighs 1000 N.

Fig:2

(b) State Laws of Coulomb's Friction or laws of static friction.

(c) What is angle of repose?

6 + 4 + 2 = 12

Group – D

6.

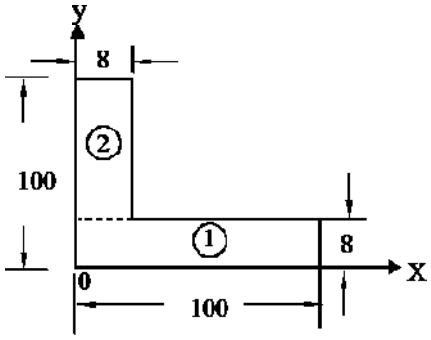

Fig.3

(a) Locate the centroid of the area as shown in Fig.3. All the dimensions are in mm.

(b)

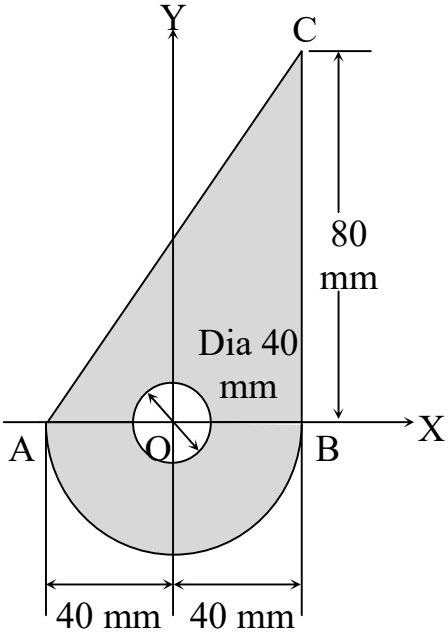

Fig. 4

6 + 6 = 12

Determine the moment of inertia of the shaded area with respect to the given x axis as shown in Fig. 4.

7. (a) Define (i) Longitudinal Strain, (ii) Factor of safety. Give their SI unit.

(b)

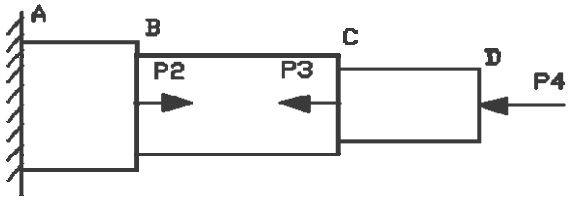

Fig. 5

(3 + 3) + 6 = 12

The following details refer to the bar as shown in Fig. 5:

Portion	Length	Cross-section
AB	600 mm	40 × 40 mm
BC	800 mm	30 × 30 mm
CD	1000 mm	20 × 20 mm

If the load P_4 = 80 kN, P_2 = 60 kN and P_3 = 40 kN, find the extension of the bar, where E = 2 × 10^5 N/mm^2.

Group – E

8. (a) The position of a particle is given by, $S = 4t^3 + 3t^2 - 18t + 5$, when S is in m, t in second. Determine the velocity and acceleration at t = 3 seconds.

(b)

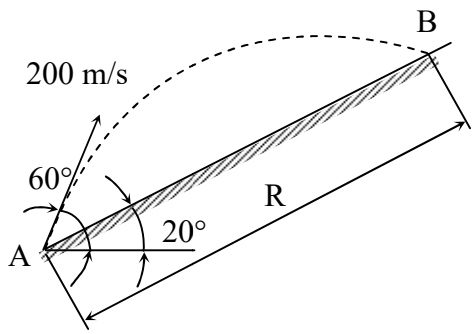

Fig.6

A projectile is launched with an initial speed of 200 m/s at an angle of 60° (Fig: 6) with respect to the horizontal. Compute the range R as measured up the incline.

(c) What is range of a projectile?

4 + 6 + 2 = 12

9. (a) A force $\vec{F} = \left(-5\hat{i} + 10\hat{j}\right)N$ causes a displacement $\vec{s} = \left(4\hat{i} + 6\hat{j}\right)$ metre. Find out the work done. What will be the magnitudes of force and displacement?

(b)

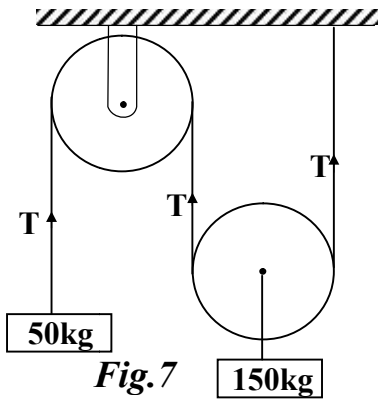

Fig.7

4 + 8 = 12

Determine the tension in the strings and accelerations of two blocks of masses 150 kg and 50 kg connected by a string and a frictionless, weightless pulley as shown in Fig.7.